Eerste berekeningen met breuken

Kleur het aangegeven breukdeel in!

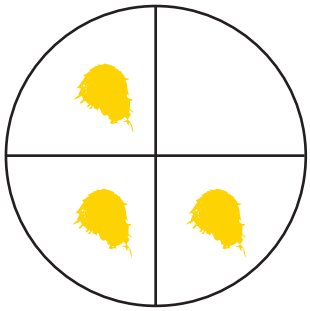

3/4

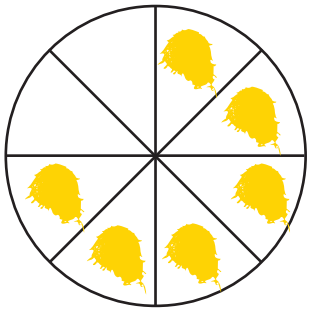

6/8

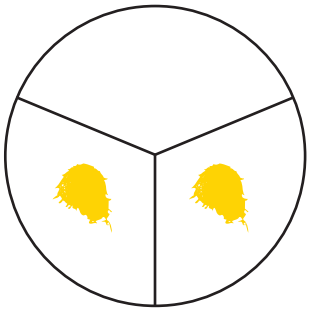

2/3

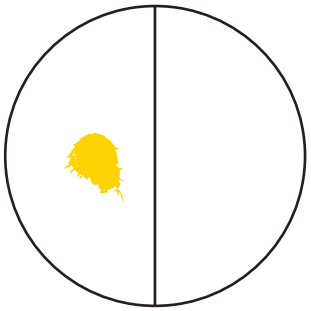

1/2

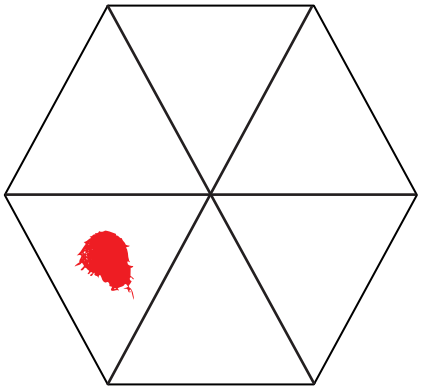

1/6

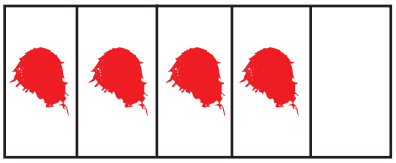

4/5

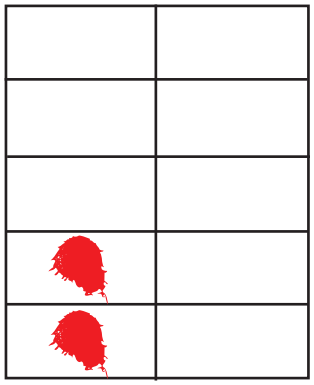

2/10

Kleur zo in dat de berekening correct is!

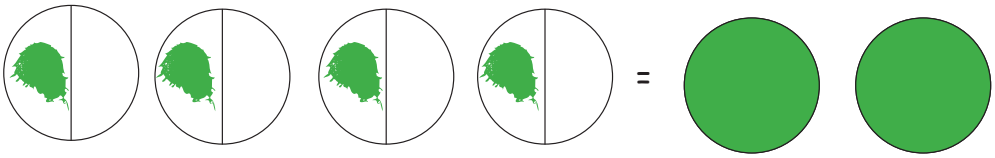

4/2 = 2 hele

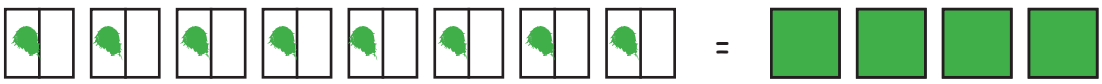

8/2 = 4 hele

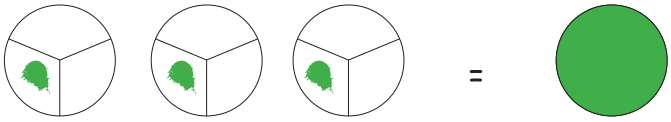

3/3 = 1 hele

JI © Aduis