Hoeveelheden benoemen

Schrijf het juiste aantal onder de afgebeelde plaatjes.

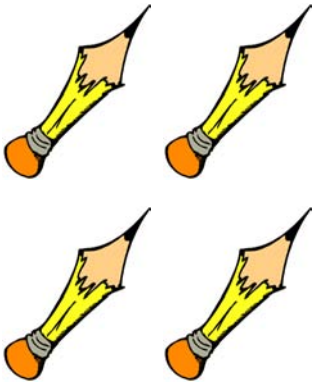

4

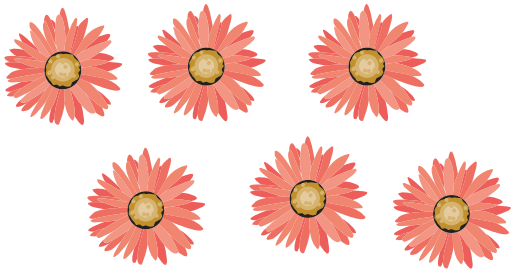

6

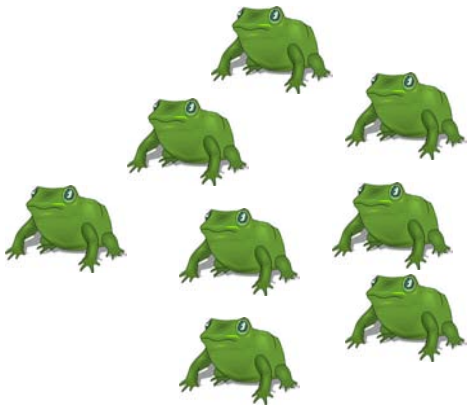

8

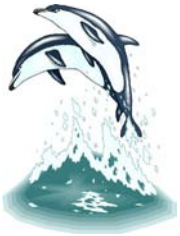

2

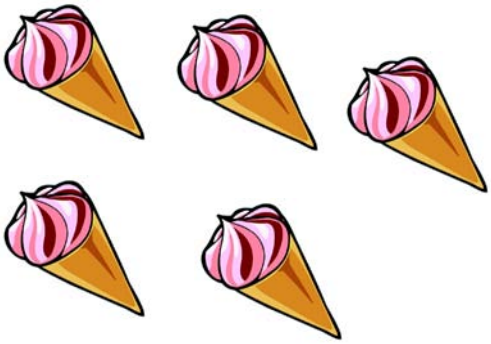

5

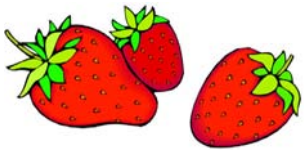

3

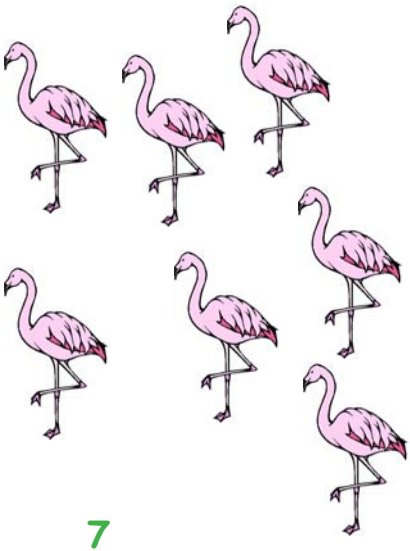

7

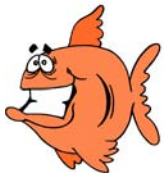

1

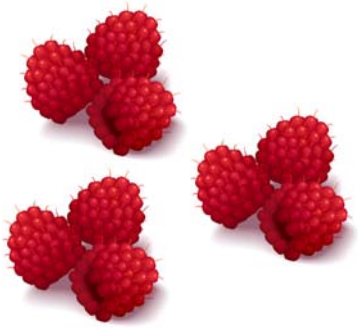

9

JI © Aduis