Malnehmen - Wie oft siehst du die Dinge?

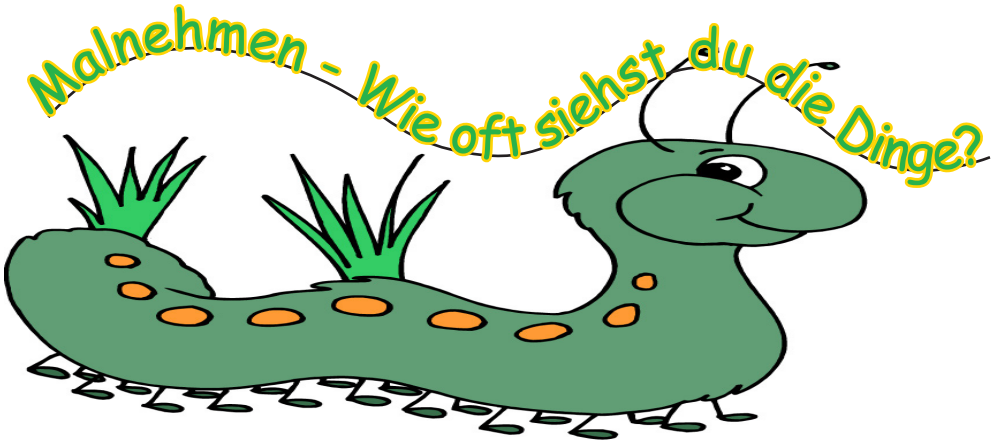

Wie oft siehst du ...?

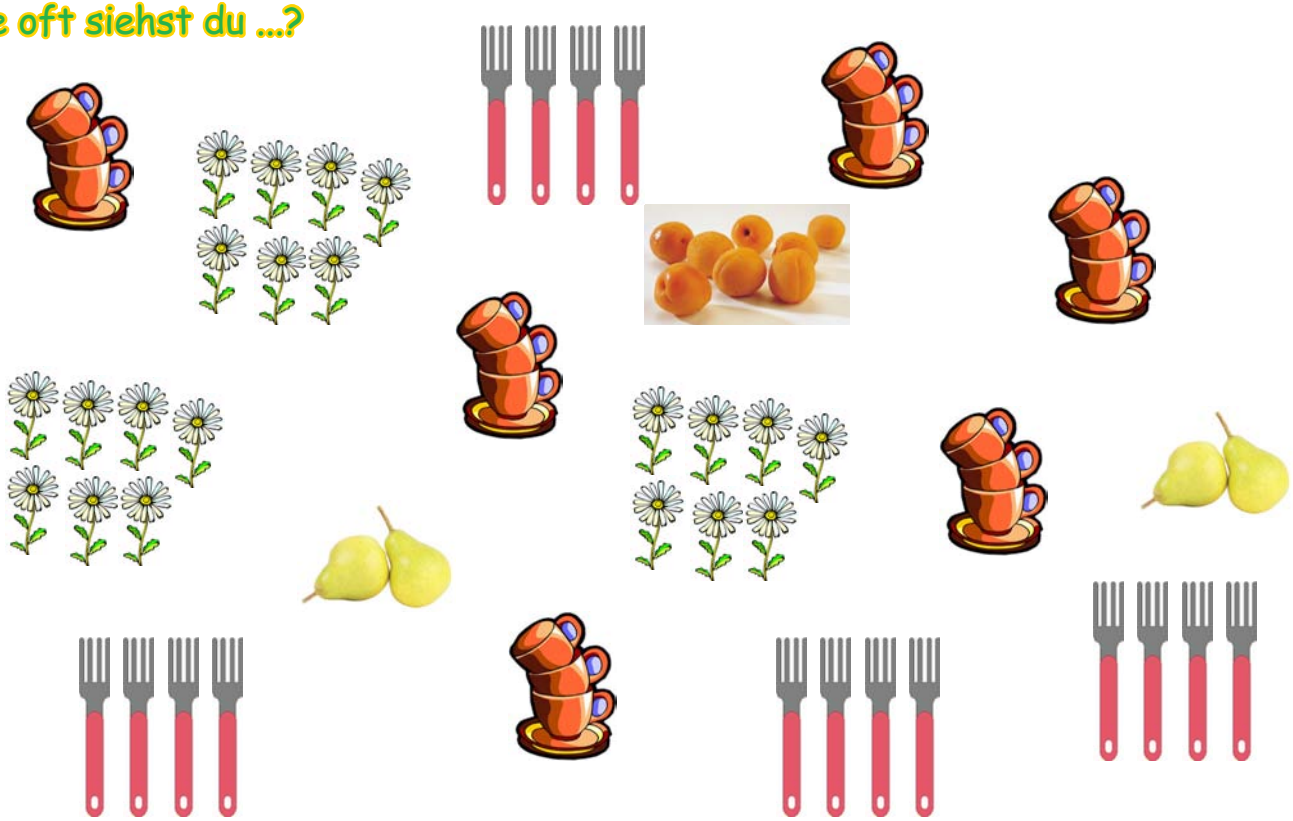

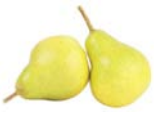

2 * 2

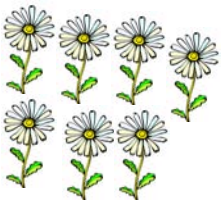

3 * 7

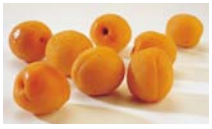

1 * 8

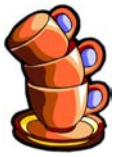

6 * 3

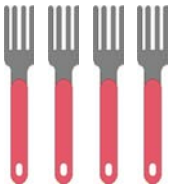

4 * 4

JI © Aduis

Welche Mengen siehst du?

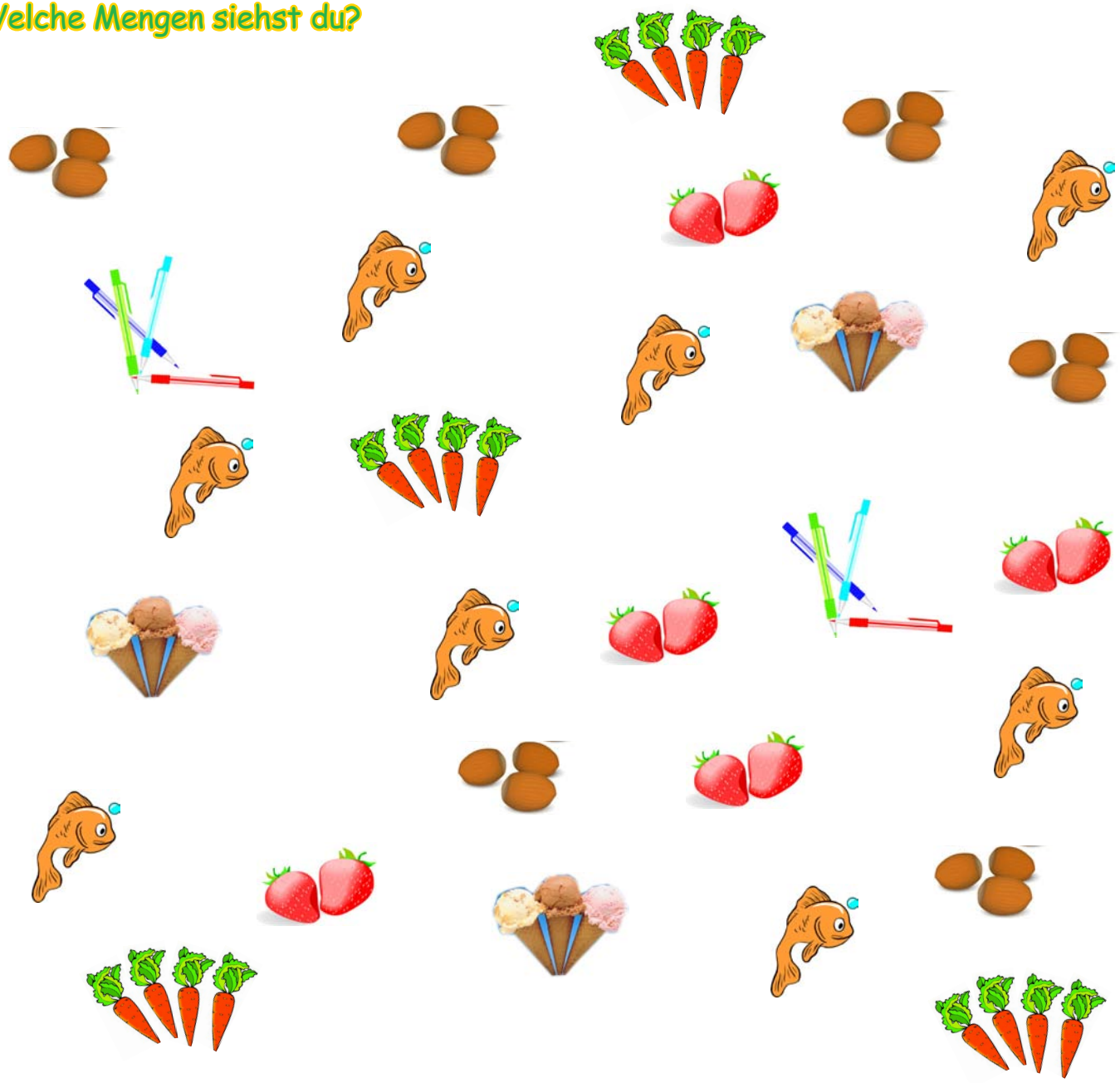

6 *	3	3 *	3
2 *	4	5 *	2
8 *	1	4 *	4

JI © Aduis